NAME _____ DATE _____

OBSERVING THE OBJECTS

Solve. You may draw or cross off (X) by observing the objects.

1)

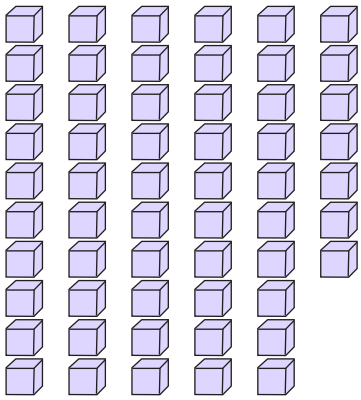

10 more than 57 is ___.

2)

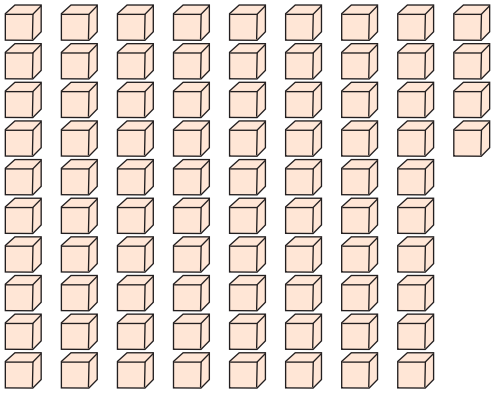

1 less than 84 is ___.

3)

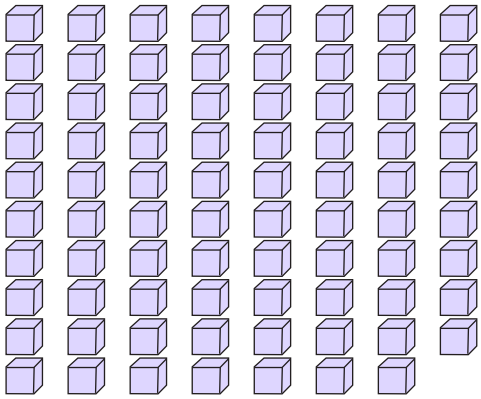

1 more than 79 is ___.

4)

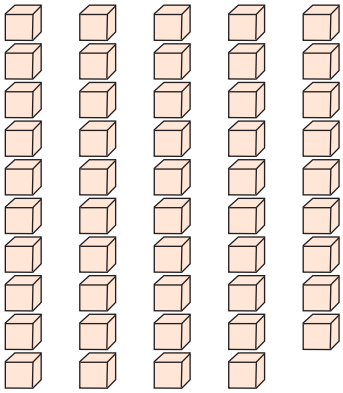

10 less than 49 is ___.

5)

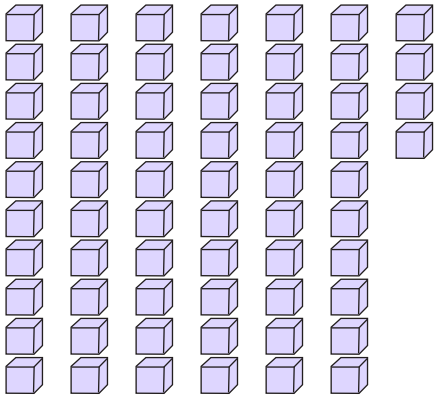

10 more than 64 is ___.

6)

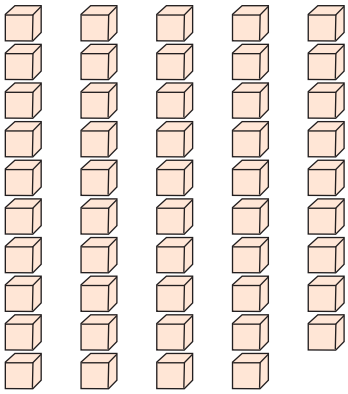

1 less than 49 is ___.

edubuzzkids.com © 2013. All Rights Reserved.